FAA AIRMAN KNOWLEDGE TESTING

APPLICANT IDENTIFICATION, INFORMATION VERIFICATION, & AUTHORIZATION REQUIREMENTS MATRIX

UAS TESTING INFORMATION

Effective August 29, 2016

UNMANNED AIRCRAFT SYSTEMS

Airman Knowledge Testing Supplement, FAA-CT-8080-2G (2016)

TEST CODE	TEST NAME	NUMBER OF QUESTIONS	AGE	ALLOTTED TIME	PASSING SCORE
UAG	Unmanned Aircraft General – Small	60	14	2	70

Acceptable form of authorization for the UAG test:

- Requires NO instructor endorsement or other form of written authorization.

Acceptable forms of retest authorization for the UAG test:

- Original **passing** Airman Knowledge Test Report (AKTR).
  - *NOTE: No instructor endorsement or other form of written authorization is required to retest.*
- Original **expired** AKTR.
- Original **failed** AKTR.
  - *NOTE 1: Requires a 14-day waiting period for retesting.*
  - *NOTE 2: An applicant retesting **AFTER FAILURE** is required to submit the applicable AKTR indicating failure to the testing center prior to retesting.*
  - *NOTE 3: No instructor endorsement or other form of written authorization is required to retest **AFTER FAILURE**.*
  - *NOTE 4: The original failed AKTR must be retained by the proctor and attached to the applicable daily log.*
    - *If the testing center is approved for electronic filing, the proctor must: initial the AKTR within the embossed seal; file the AKTR IAW their AKT ODA Holder's Procedures Manual; **verify the original failed AKTR has been successfully captured and stored prior to destruction**; and destroy the AKTR.*

Sample UAG Exam:

1 (Refer to FAA-CT-8080-2G, Figure 21.) What airport is located approximately 47 (degrees) 40 (minutes) N latitude and 101 (degrees) 26 (minutes) W longitude?

A. Mercer County Regional Airport.
B. Semshenko Airport.
C. Garrison Airport.

PLT064 / UA.V.B.K6a Sources for airport data: Aeronautical charts.

2 (Refer to FAA-CT-8080-2G, Figure 26.) What does the line of latitude at area 4 measure?

A. The degrees of latitude east and west of the Prime Meridian.
B. The degrees of latitude north and south from the equator.
C. The degrees of latitude east and west of the line that passes through Greenwich, England.

PLT064 / UA.V.B.K6a Sources for airport data: Aeronautical charts.

3 (Refer to FAA-CT-8080-2G, Figure 23, area 3.) What is the floor of the Savannah Class C airspace at the shelf area (outer circle)?

A. 1,300 feet AGL.
B. 1,300 feet MSL.
C. 1,700 feet MSL.

PLT040 / UA.II.A.K1b General airspace: Class C controlled airspace.

4 (Refer to FAA-CT-8080-2G, Figure 59, area 2.) The chart shows a gray line with "VR1667, VR1617, VR1638, and VR1668." Could this area present a hazard to the operations of a small UA?

A. No, all operations will be above 400 feet.
B. Yes, this is a Military Training Route from 1,500 feet AGL.
C. Yes, the defined route provides traffic separation to manned aircraft.

PLT064 / UA.II.A.K2 Special use within airspace. (Prohibited, restricted, warning, military operations, alert, and controlled firing.)

5 According to 14 CFR part 107 the remote pilot-in-command (PIC) of a small unmanned aircraft planning to operate within Class C airspace

A. must use a visual observer.
B. is required to file a flight plan.
C. is required to receive ATC authorization.

PLT161 / UA.II.A.K1b General airspace: Class C controlled airspace.

6 (Refer to FAA-CT-8080-2G, Figure 21.) You have been hired by a farmer to use your small UA to inspect his crops. The area that you are to survey is in the Devil`s Lake West MOA, east of area 2. How would you find out if the MOA is active?

A. Refer to the legend for special use airspace phone number.
B. This information is available in the Small UAS database.
C. In the Military Operations Directory.

PLT064 / UA.II.A.K2 Special use within airspace. (Prohibited, restricted, warning, military operations, alert, and controlled firing.)

7 (Refer to FAA-CT-8080-2G, Figure 20, area.) How would a remote PIC "CHECK NOTAMS" as noted in the CAUTION box regarding the unmarked balloon?

A. By utilizing the B4UFLY mobile application.
B. By contacting the FAA district office.
C. By obtaining a briefing via an online source such as: 1800WXBrief.com.

PLT037 / UA.II.B.K7 Notice to Airmen (NOTAMs) System process to include calling flight service, establish a NOTAM, and advising of flight intentions.

8 To ensure that the unmanned aircraft center of gravity (CG) limits are not exceeded, follow the aircraft loading instructions specified in the

A. Pilot's Operating Handbook or UAS Flight Manual.
B. Aeronautical Information Manual (AIM).
C. Aircraft Weight and Balance Handbook.

PLT313 / UA.IV.A.K1b General loading and performance: Balance, stability, and center of gravity.

9 When operating an unmanned airplane, the remote pilot should consider that the load factor on the wings may be increased anytime

A. the CG is shifted rearward to the aft CG limit.
B. the airplane is subjected to maneuvers other than straight and level flight.
C. the gross weight is reduced.

PLT310 / UA.IV.A.K3 Determining performance.

10 A stall occurs when the smooth airflow over the unmanned airplane`s wing is disrupted, and the lift degenerates rapidly. This is caused when the wing

A. exceeds the maximum speed.
B. exceeds maximum allowable operating weight.
C. exceeds it`s critical angle of attack.

PLT312 / UA.IV.A.K1b General loading and performance: Balance, stability, and center of gravity.

11 (Refer to FAA-CT-8080-2G, Figure 2.) If an unmanned airplane weighs 33 pounds, what approximate weight would the airplane structure be required to support during a 30° banked turn while maintaining altitude?

A. 34 pounds.
B. 47 pounds.
C. 38 pounds.

PLT309 / UA.IV.A.K3 Determining performance.

12 Which is true regarding the presence of alcohol within the human body?

A. A small amount of alcohol increases vision acuity.
B. Consuming an equal amount of water will increase the destruction of alcohol and alleviate a hangover.
C. Judgment and decision-making abilities can be adversely affected by even small amounts of alcohol.

PLT205 / UA.V.E.K2 Drugs and alcohol use.

13 When using a small UA in a commercial operation, who is responsible for briefing the participants about emergency procedures?

A. The FAA inspector-in-charge.
B. The lead visual observer.
C. The remote PIC.

PLT441 / UA.V.C.K1 Emergency planning and communication.

14 To avoid a possible collision with a manned airplane, you estimate that your small UA climbed to an altitude greater than 600 feet AGL. To whom must you report the deviation?

A. Air Traffic Control.
B. The National Transportation Safety Board.
C. Upon request of the Federal Aviation Administration.

PLT403 / UA.V.C.K1 Emergency planning and communication.

15 (Refer to FAA-CT-8080-2G, Figure 26, area 2.) While monitoring the Cooperstown CTAF you hear an aircraft announce that they are midfield left downwind to RWY 13. Where would the aircraft be relative to the runway?

A. The aircraft is East.
B. The aircraft is South.
C. The aircraft is West.

PLT146 / UA.V.A.K3 Recommended traffic advisory procedures. (such as: self-announcing of position and intentions by manned aviation operations and activities.)

16 Under what condition should the operator of a small UA establish scheduled maintenance protocol?

A. When the manufacturer does not provide a maintenance schedule.
B. UAS does not need a required maintenance schedule.
C. When the FAA requires you to, following an accident.

PLT446 / UA.V.F.K1 Basic maintenance.

17 According to 14 CFR part 107, the responsibility to inspect the small UAS to ensure it is in a safe operating condition rests with the

A. remote pilot-in-command.
B. visual observer.
C. owner of the small UAS.

PLT372 / UA.V.F.K2 Preflight inspection.

18 Identify the hazardous attitude or characteristic a remote pilot displays while taking risks in order to impress others?

A. Impulsivity.
B. Invulnerability.
C. Macho.

PLT232 / UA.V.D.K4 Hazardous attitudes.

19 You are a remote pilot for a co-op energy service provider. You are to use your UA to inspect power lines in a remote area 15 hours away from your home office. After the drive, fatigue impacts your abilities to complete your assignment on time. Fatigue can be recognized

A. easily by an experienced pilot.
B. as being in an impaired state.
C. by an ability to overcome sleep deprivation.

PLT272 / UA.V.E.K5 Stress and fatigue.

20 Safety is an important element for a remote pilot to consider prior to operating an unmanned aircraft system. To prevent the final "link" in the accident chain, a remote pilot must consider which methodology?

A. Crew Resource Management.
B. Safety Management System.
C. Risk Management.

PLT104 / UA.V.D.K1 Aeronautical Decision Making (ADM).

21 When adapting crew resource management (CRM) concepts to the operation of a small UA, CRM must be integrated into

A. the flight portion only.
B. all phases of the operation.
C. the communications only.

PLT104 / UA.V.D.K2 Crew Resource Management (CRM).

22 You have been hired as a remote pilot by a local TV news station to film breaking news with a small UA. You expressed a safety concern and the station manager has instructed you to "fly first, ask questions later." What type of hazardous attitude does this attitude represent?

A. Machismo.
B. Invulnerability.
C. Impulsivity.

PLT103 / UA.V.D.K4 Hazardous attitudes.

23 A local TV station has hired a remote pilot to operate their small UA to cover breaking news stories. The remote pilot has had multiple near misses with obstacles on the ground and two small UAS accidents. What would be a solution for the news station to improve their operating safety culture?

A. The news station should implement a policy of no more than five crashes/incidents within 6 months.
B. The news station does not need to make any changes; there are times that an accident is unavoidable.
C. The news station should recognize hazardous attitudes and situations and develop standard operating procedures that emphasize safety.

PLT103 / UA.V.D.K1 Aeronautical Decision Making (ADM).

24 (Refer to FAA-CT-8080-2G, Figure 22, area 2.) At Coeur D`Alene which frequency should be used as a Common Traffic Advisory Frequency (CTAF) to monitor airport traffic?

A. 122.05 MHz.
B. 135.075 MHz.
C. 122.8 MHz.

PLT064 / UA.V.B.K6a Sources for airport data: Aeronautical charts.

25 (Refer to FAA-CT-8080-2G, Figure 26, area 4.) You have been hired to inspect the tower under construction at 46.9N and 98.6W, near Jamestown Regional (JMS). What must you receive prior to flying your unmanned aircraft in this area?

A. Authorization from the military.
B. Authorization from ATC.
C. Authorization from the National Park Service.

PLT101 / UA.V.B.K6a Sources for airport data: Aeronautical charts.

26 (Refer to FAA-CT-8080-2G, Figure 20, area 3.) With ATC authorization, you are operating your small unmanned aircraft approximately 4 SM southeast of Elizabeth City Regional Airport (ECG). What hazard is indicated to be in that area?

A. High density military operations in the vicinity.
B. Unmarked balloon on a cable up to 3,008 feet AGL.
C. Unmarked balloon on a cable up to 3,008 feet MSL.

PLT064 / UA.V.B.K6a Sources for airport data: Aeronautical charts.

27 The most comprehensive information on a given airport is provided by

A. the Chart Supplements U.S. (formerly Airport Facility Directory).
B. Notices to Airmen (NOTAMS).
C. Terminal Area Chart (TAC).

PLT281 / UA.V.B.K6b Sources for airport data: Chart Supplements U.S. (formerly Airport/facility directory)

28 According to 14 CFR part 107, who is responsible for determining the performance of a small unmanned aircraft?

A. Remote pilot-in-command.
B. Manufacturer.
C. Owner or operator.

PLT454 / UA.I.B.K20 Preflight familiarization, inspection, and actions for aircraft operations.

29 Which technique should a remote pilot use to scan for traffic? A remote pilot should

A. systematically focus on different segments of the sky for short intervals.
B. concentrate on relative movement detected in the peripheral vision area.
C. continuously scan the sky from right to left.

PLT530 / UA.I.B.K1 Registration requirements for small unmanned aircraft systems.

30 Under what condition would a small UA not have to be registered before it is operated in the United States?

A. When the aircraft weighs less than .55 pounds on takeoff, including everything that is on-board or attached to the aircraft.
B. When the aircraft has a takeoff weight that is more than .55 pounds, but less than 55 pounds, not including fuel and necessary attachments.
C. All small UAS need to be registered regardless of the weight of the aircraft before, during, or after the flight.

PLT530 / UA.I.B.K1 Registration requirements for small unmanned aircraft systems.

31 According to 14 CFR part 48, when must a person register a small UA with the Federal Aviation Administration?

A. All civilian small UAs weighing greater than .55 pounds must be registered regardless of its intended use.
B. When the small UA is used for any purpose other than as a model aircraft.
C. Only when the operator will be paid for commercial services.

PLT530 / UA.I.B.K1 Registration requirements for small unmanned aircraft systems.

32 According to 14 CFR part 48, when would a small UA owner not be permitted to register it?

A. The owner is less than 13 years of age.
B. All persons must register their small UA.
C. If the owner does not have a valid United States driver's license.

PLT530 / UA.I.B.K1 Registration requirements for small unmanned aircraft systems.

33 According to 14 CFR part 107, how may a remote pilot operate an unmanned aircraft in class C airspace?

A. The remote pilot must have prior authorization from the Air Traffic Control (ATC) facility having jurisdiction over that airspace.
B. The remote pilot must monitor the Air Traffic Control (ATC) frequency from launch to recovery.
C. The remote pilot must contact the Air Traffic Control (ATC) facility after launching the unmanned aircraft.

PLT161 / UA.I.B.K16 Prior authorization required for operation in certain airspace.

34 According to 14 CFR part 107, what is required to operate a small UA within 30 minutes after official sunset?

A. Use of anti-collision lights.
B. Must be operated in a rural area.
C. Use of a transponder.

PLT119 / UA.I.B.K9 Daylight operation.

35 You have received an outlook briefing from flight service through 1800wxbrief.com. The briefing indicates you can expect a low-level temperature inversion with high relative humidity. What weather conditions would you expect?

A. Smooth air, poor visibility, fog, haze, or low clouds.
B. Light wind shear, poor visibility, haze, and light rain.
C. Turbulent air, poor visibility, fog, low stratus type clouds, and showery precipitation.

PLT226 / UA.III.B.K1i Weather theory: Fog.

36 What effect does high density altitude have on the efficiency of a UA propeller?

A. Propeller efficiency is increased.
B. Propeller efficiency is decreased.
C. Density altitude does not affect propeller efficiency.

PLT351 / UA.III.B.K1a Weather theory: Density altitude.

37 What are characteristics of a moist, unstable air mass?

A. Turbulence and showery precipitation.
B. Poor visibility and smooth air.
C. Haze and smoke.

PLT511 / UA.III.B.K1d Weather theory: Air masses and fronts.

38 What are the characteristics of stable air?

A. Good visibility and steady precipitation.
B. Poor visibility and steady precipitation.
C. Poor visibility and intermittent precipitation.

PLT173 / UA.III.B.K1c Weather theory: Atmospheric stability, pressure, and temperature.

39 (Refer to FAA-CT-8080-2G, Figure 12.) The wind direction and velocity at KJFK is from

A. 180° true at 4 knots.
B. 180° magnetic at 4 knots.
C. 040° true at 18 knots.

PLT059 / UA.III.A.K2 Aviation routine weather reports (METAR).

40 (Refer to FAA-CT-8080-2G, Figure 12.) What are the current conditions for Chicago Midway Airport (KMDW)?

A. Sky 700 feet overcast, visibility 1-1/2SM, rain.
B. Sky 7000 feet overcast, visibility 1-1/2SM, heavy rain.
C. Sky 700 feet overcast, visibility 11, occasionally 2SM, with rain.

PLT059 / UA.III.A.K2 Aviation routine weather reports (METAR).

Angle of bank Φ	Load factor n
0°	1.0
10°	1.015
30°	1.154
45°	1.414
60°	2.000
70°	2.923
80°	5.747
85°	11.473
90°	∞

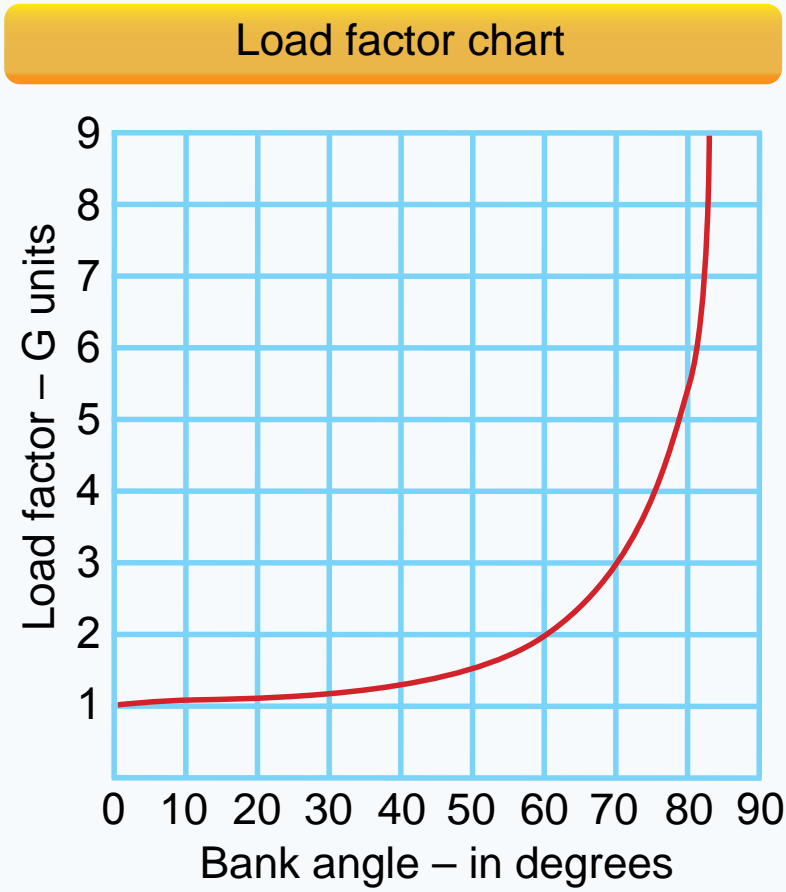

FIGURE 2.—Load Factor Chart.

METAR KINK 121845Z 11012G18KT 15SM SKC 25/17 A3000
METAR KBOI 121854Z 13004KT 30SM SCT150 17/6 A3015
METAR KLAX 121852Z 25004KT 6SM BR SCT007 SCT250 16/15 A2991
SPECI KMDW 121856Z 32005KT 1 1/2SM RA OVC007 17/16 A2980 RMK RAB35
SPECI KJFK 121853Z 18004KT 1/2SM FG R04/2200 OVC005 20/18 A3006

FIGURE 12.—Aviation Routine Weather Reports (METAR).

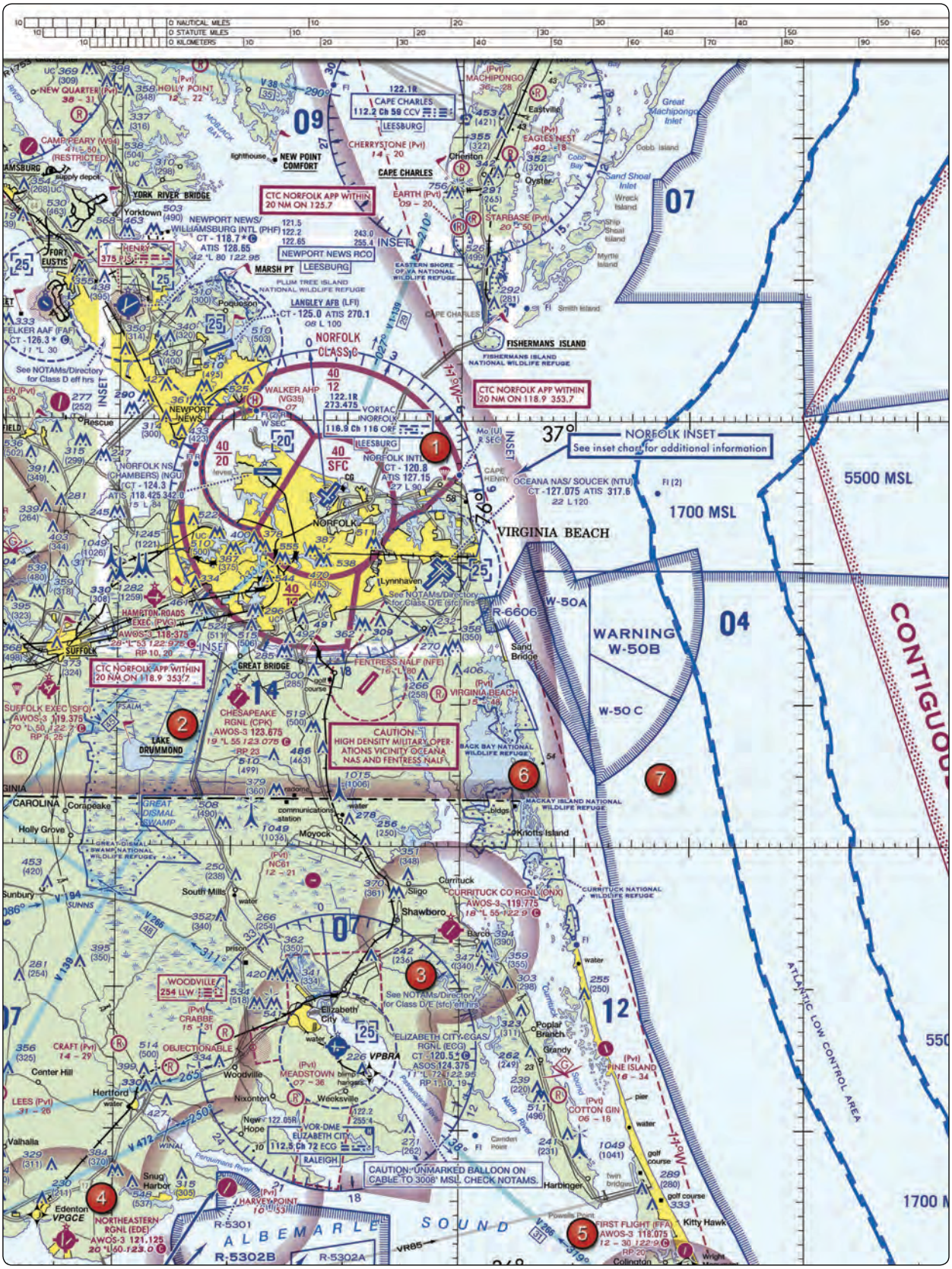

FIGURE 20.—Sectional Chart Excerpt.

NOTE: Chart is not to scale and should not be used for navigation. Use associated scale.

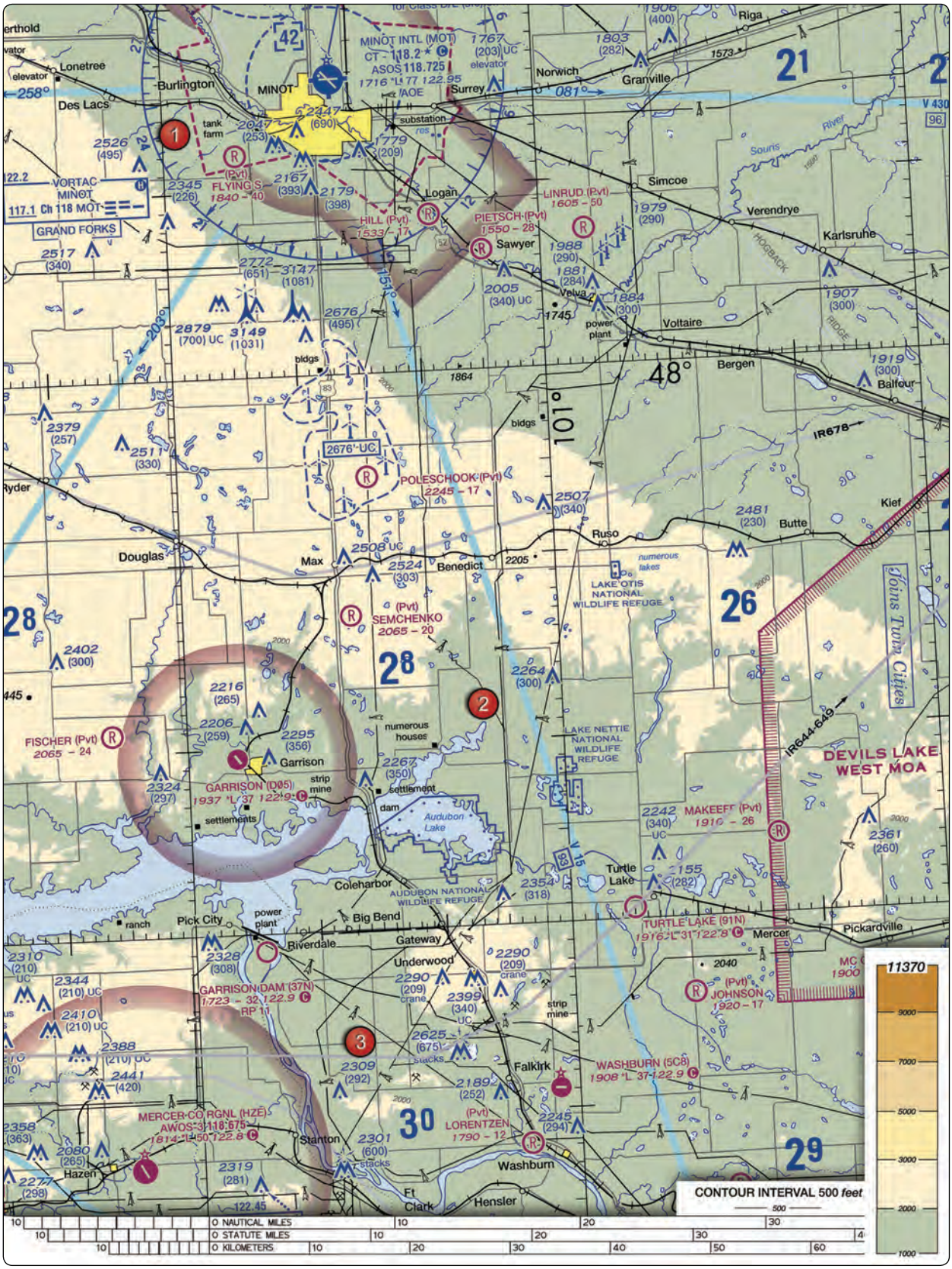

FIGURE 21.—Sectional Chart Excerpt.

NOTE: Chart is not to scale and should not be used for navigation. Use associated scale.

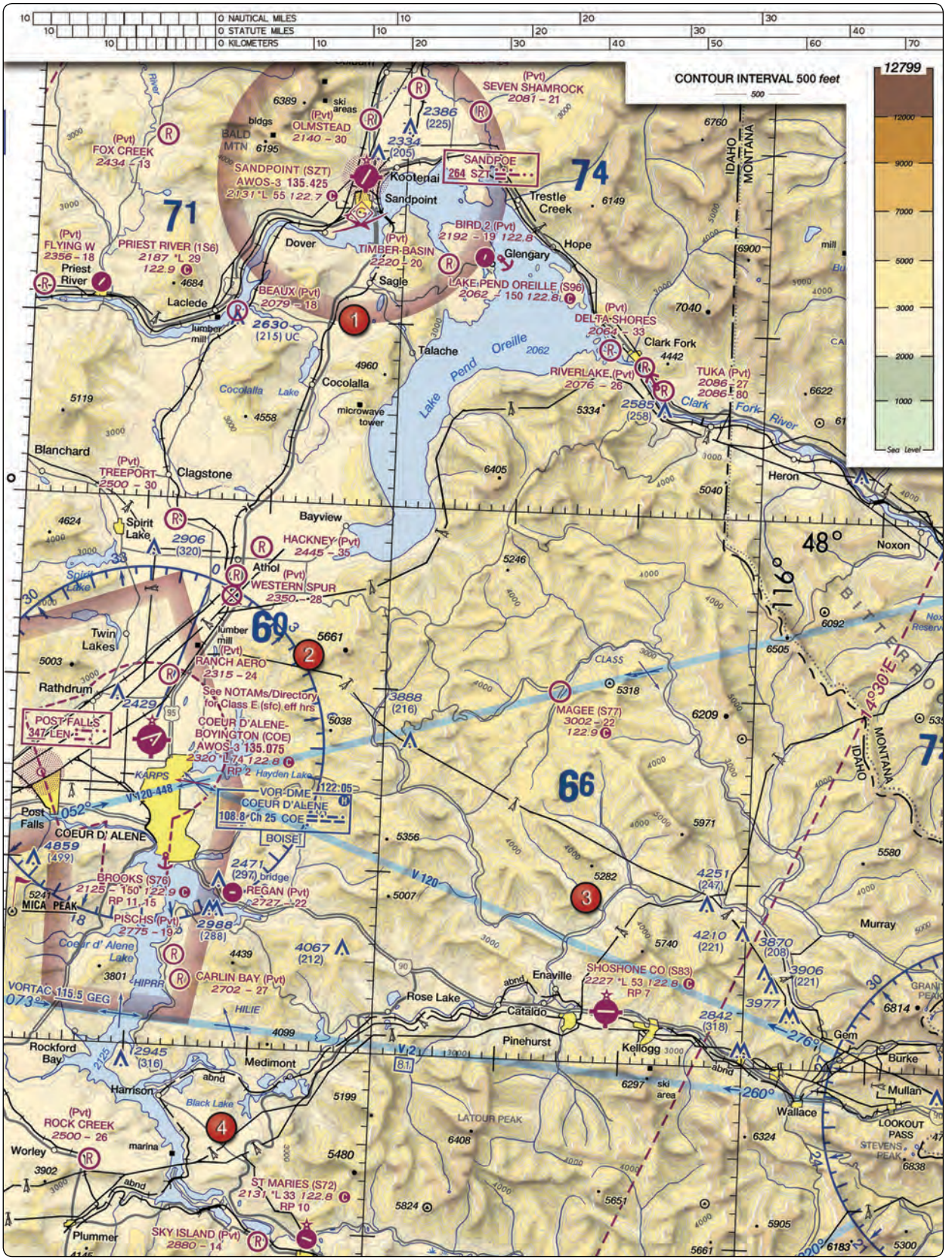

FIGURE 22.—Sectional Chart Excerpt.

NOTE: Chart is not to scale and should not be used for navigation. Use associated scale.

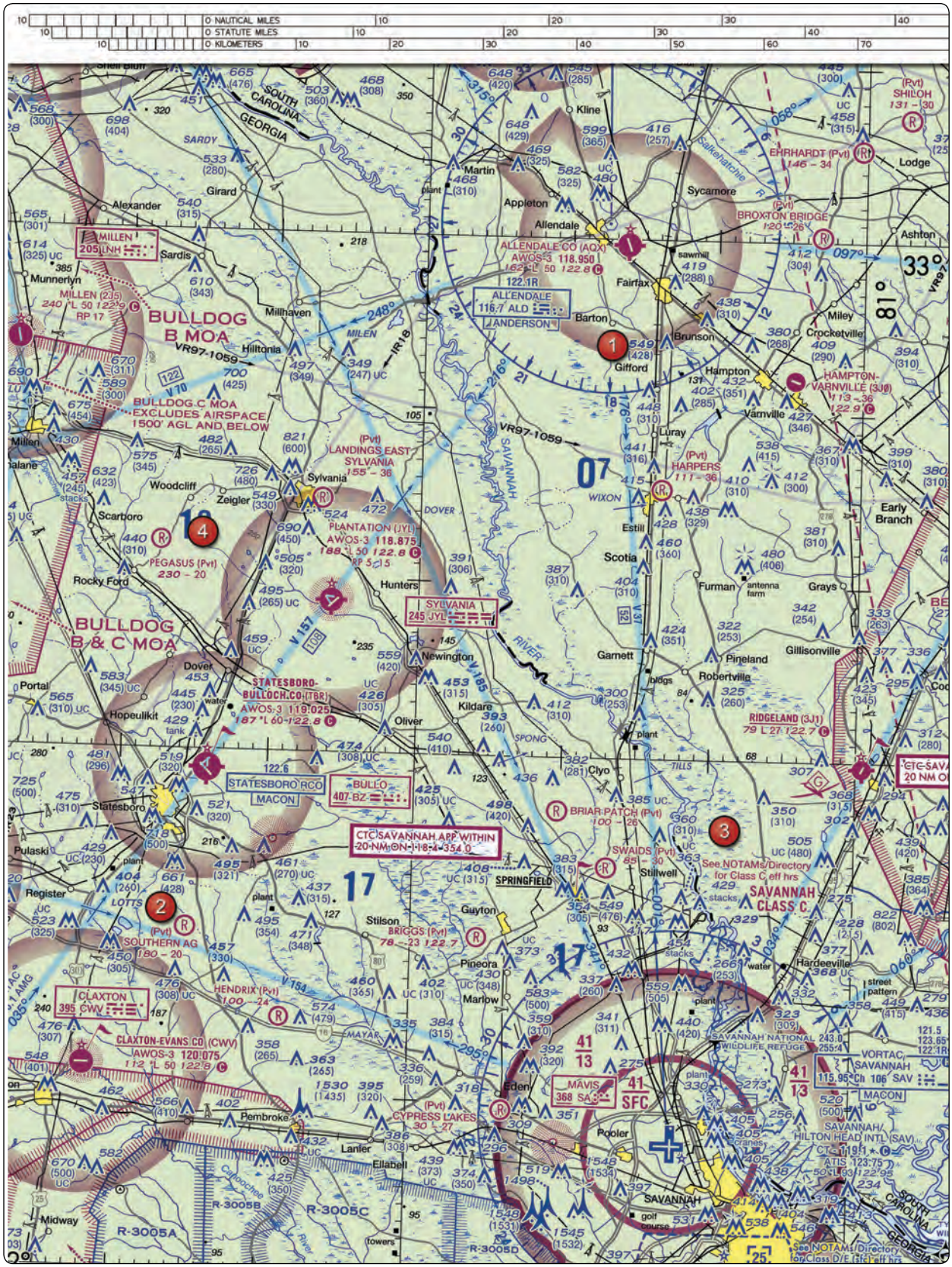

FIGURE 23.—Sectional Chart Excerpt.

NOTE: Chart is not to scale and should not be used for navigation. Use associated scale.

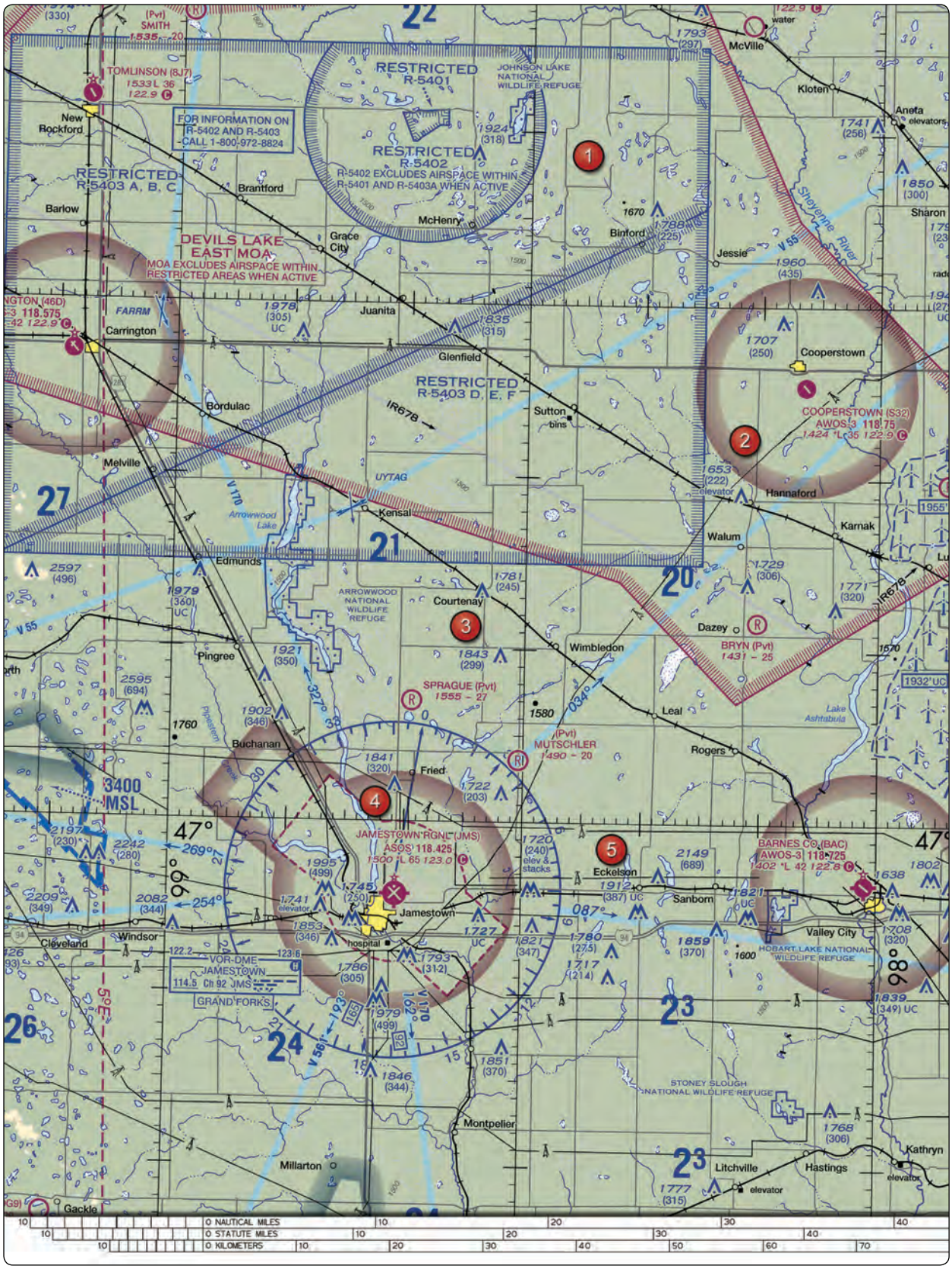

FIGURE 26.—Sectional Chart Excerpt.

NOTE: Chart is not to scale and should not be used for navigation. Use associated scale.

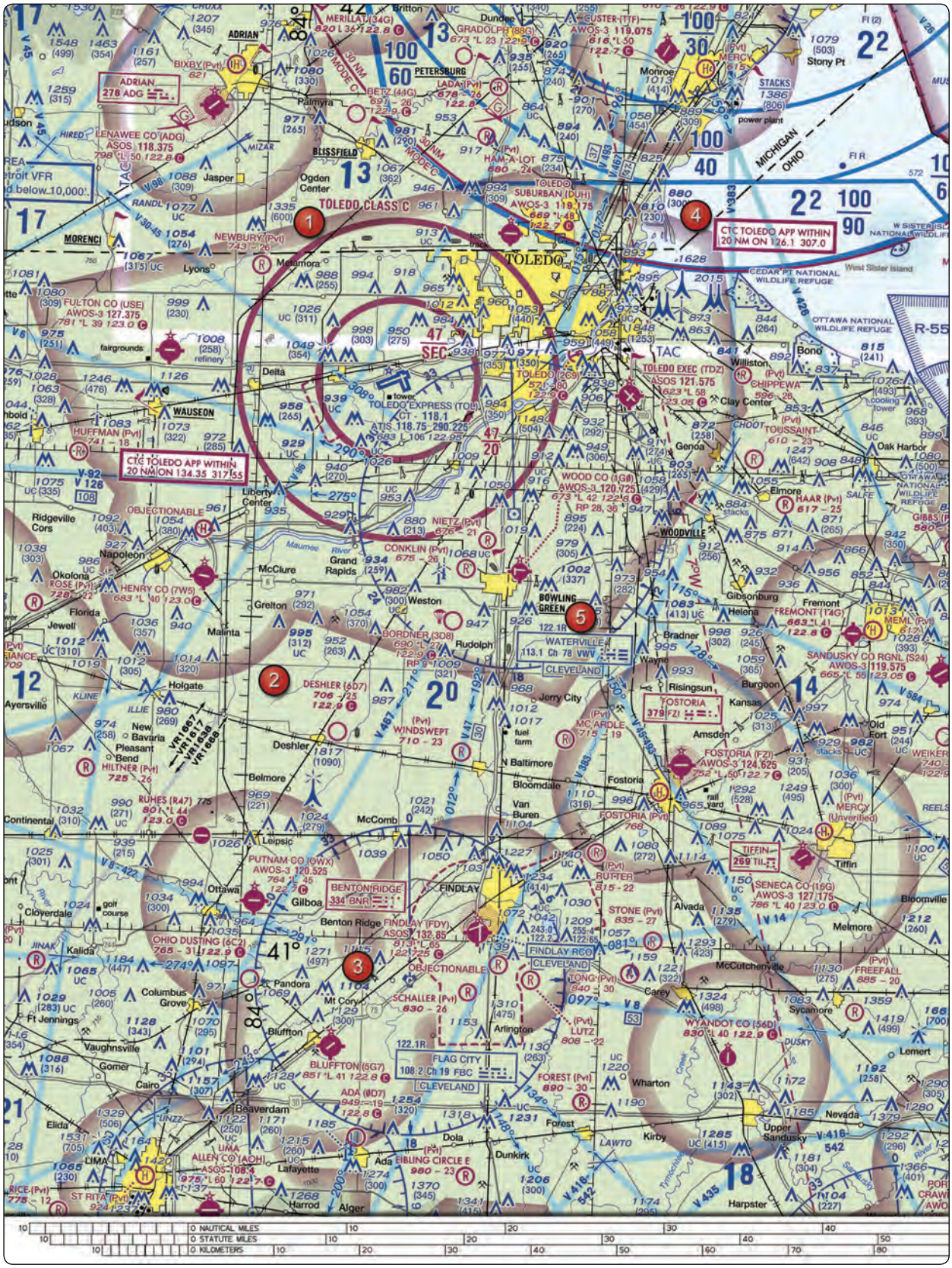

FIGURE 59.—Sectional Chart Excerpt.
NOTE: Chart is not to scale and should not be used for navigation. Use associated scale.